

ARALIK AYI


BİLGİSAYARSIZ KODLAMA
ETKİNLİKLERİ DERGİSİ



ADIM ADIM KODLUYORUM

ADIM ADIM KODLUYORUM



BİZİ TAKİP EDİN






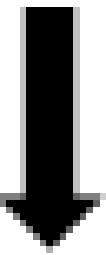
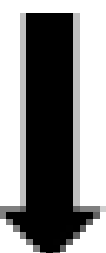
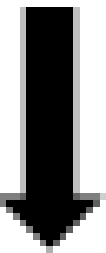
 Adım Adım Kodluyorum  @kodluyorum10




 @adimadimkodluyorum  Adım Adım Kodluyorum



Örnek kutudaki okları boş kutudaki uygun yerlere çizelim.


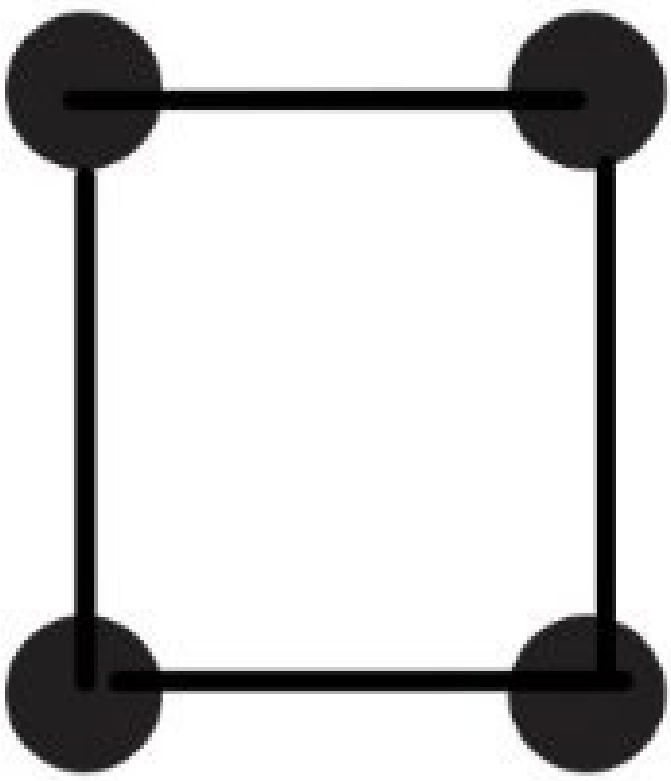

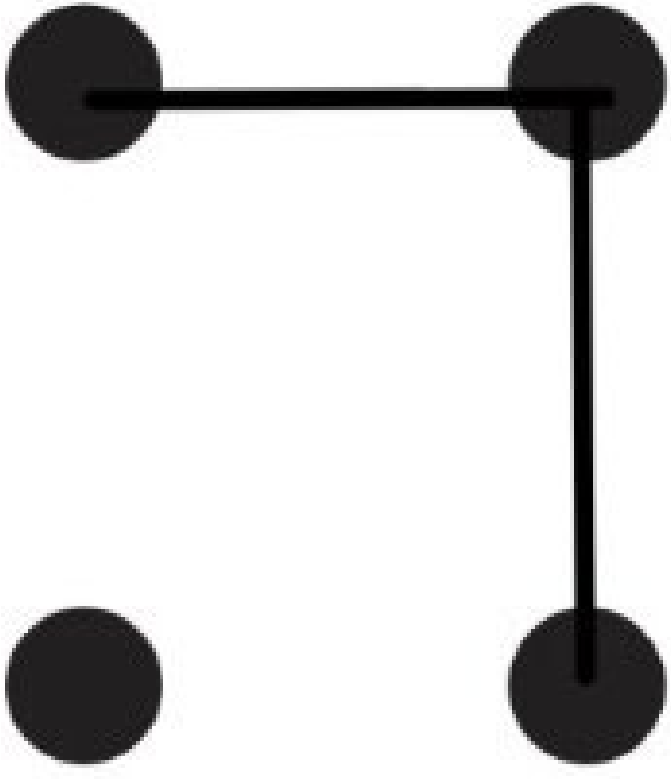

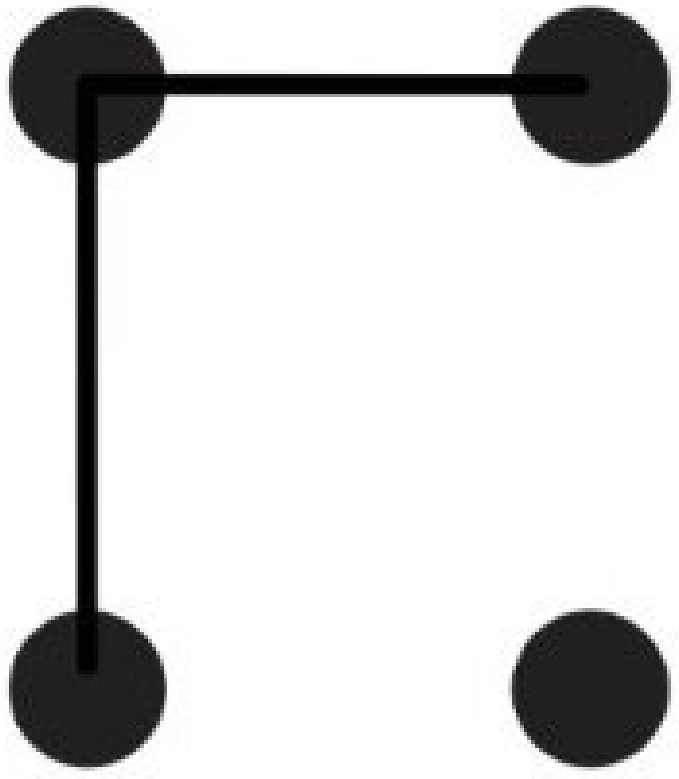

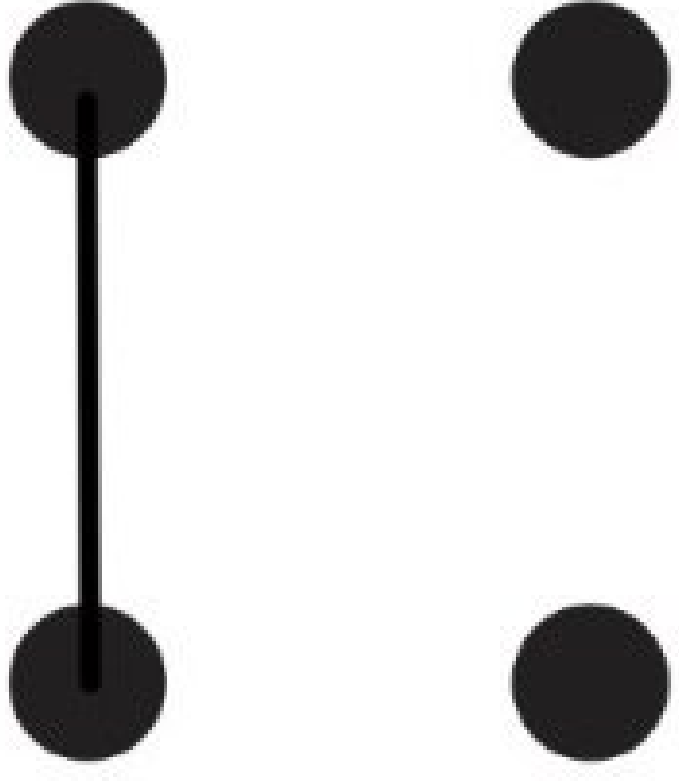
		
		
		


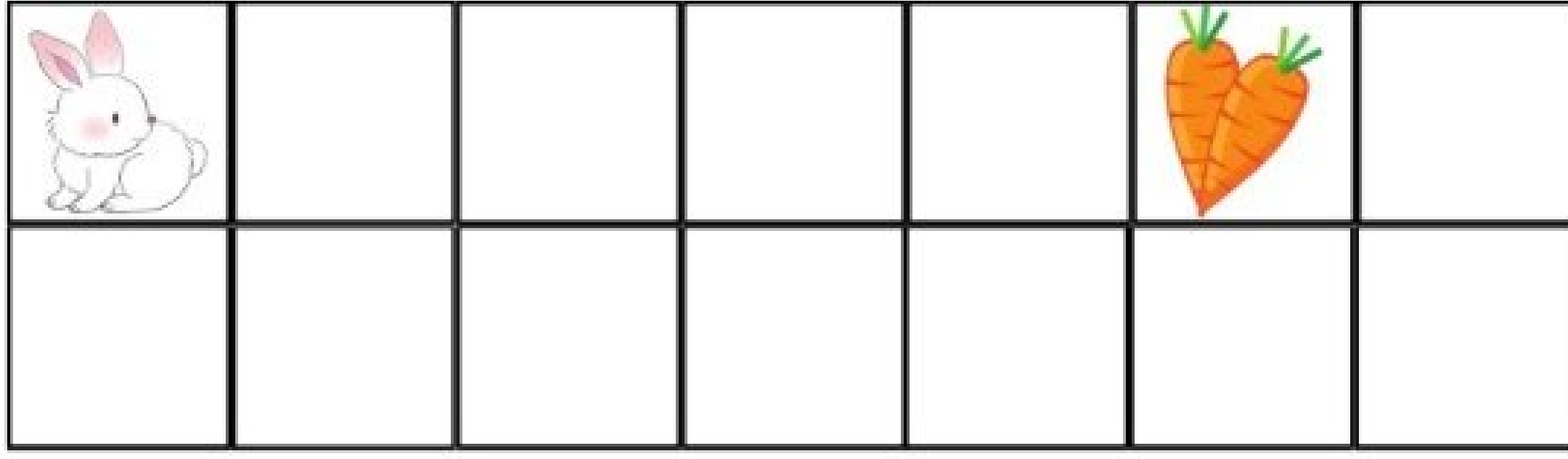
		
		
		

HAZIRLAYAN: NAZİFE KOÇAK-ALTINOLUK ZEHRA BAYSAL ANAOKULU
EDREMİT/BALIKESİR



YÖNERGE: AŞAĞIDAKİ NOKTALI YERDEKİ ŞEKİLLERİN AYNISINI YAN
TARAFINDAKİ BOŞ NOKTALARA YAPAR MISIN?





Nihan GÖRGÜ - Marmara Anaokulu - Marmara / BALIKESİR



Tavşanın havuca ulaşabilmesi için ileri doğru → kaç kutu ilerlemesi gerekir. yandaki kutuya yazalım.












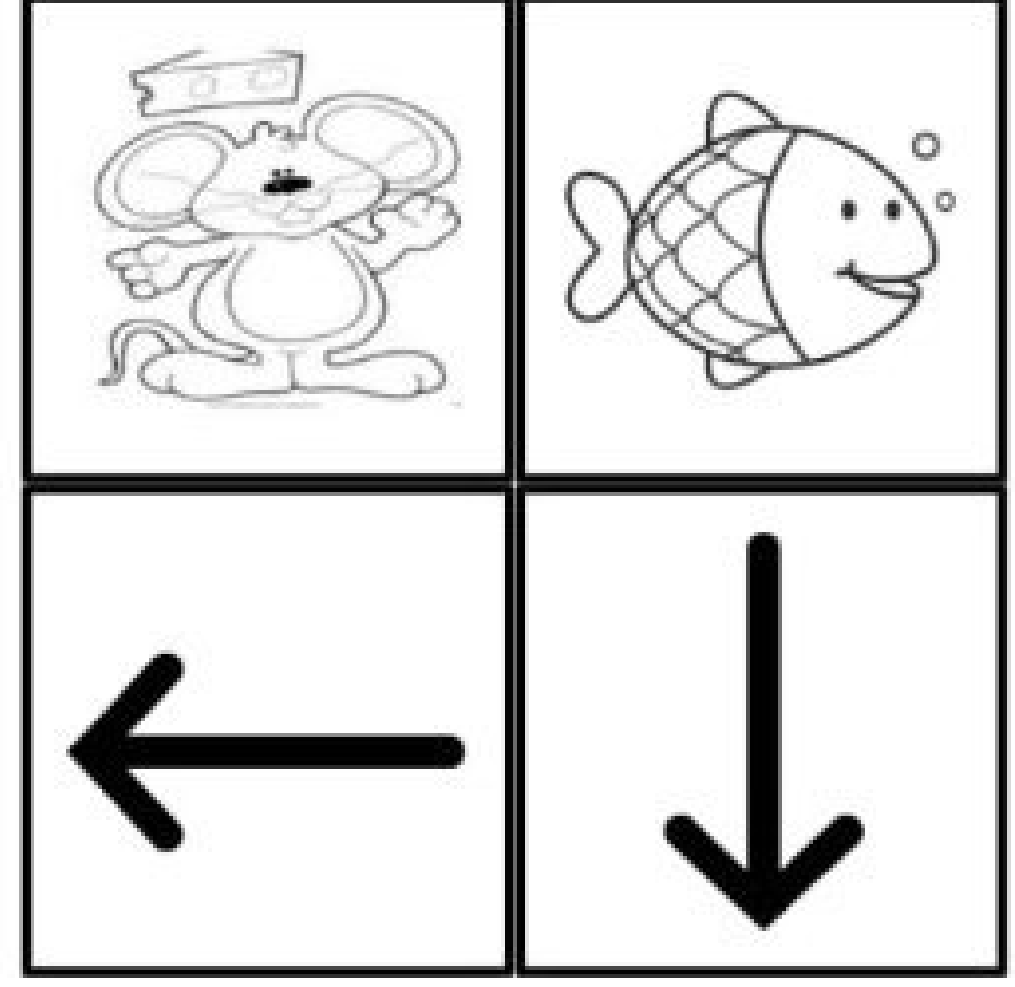

Tavşanın havuca ulaşabilmesi için aşağı doğru ↓ kaç kutu ilerlemesi gerekir. yandaki kutuya yazalım.



Tavşanın havuca ulaşabilmesi için yukarı doğru ↑ kaç kutu ilerlemesi gerekir.





GÖRSEL KODLAMA

Aşağıdaki resimlerle eşleşen okların aynılarını alta verilen boş kutucuklardan uygun olanlara çizelim.


















ADIM ADIM KODLUYORUM PROJESİ BİLGİSAYARSIZ KODLAMA ÇALIŞMA SAYFASI

Hazırlayan: E. Senem ALTINDAĞ METİN Bakacak Şehit Yüksel Bayhan İlkokulu Karesi/BALIKESİR

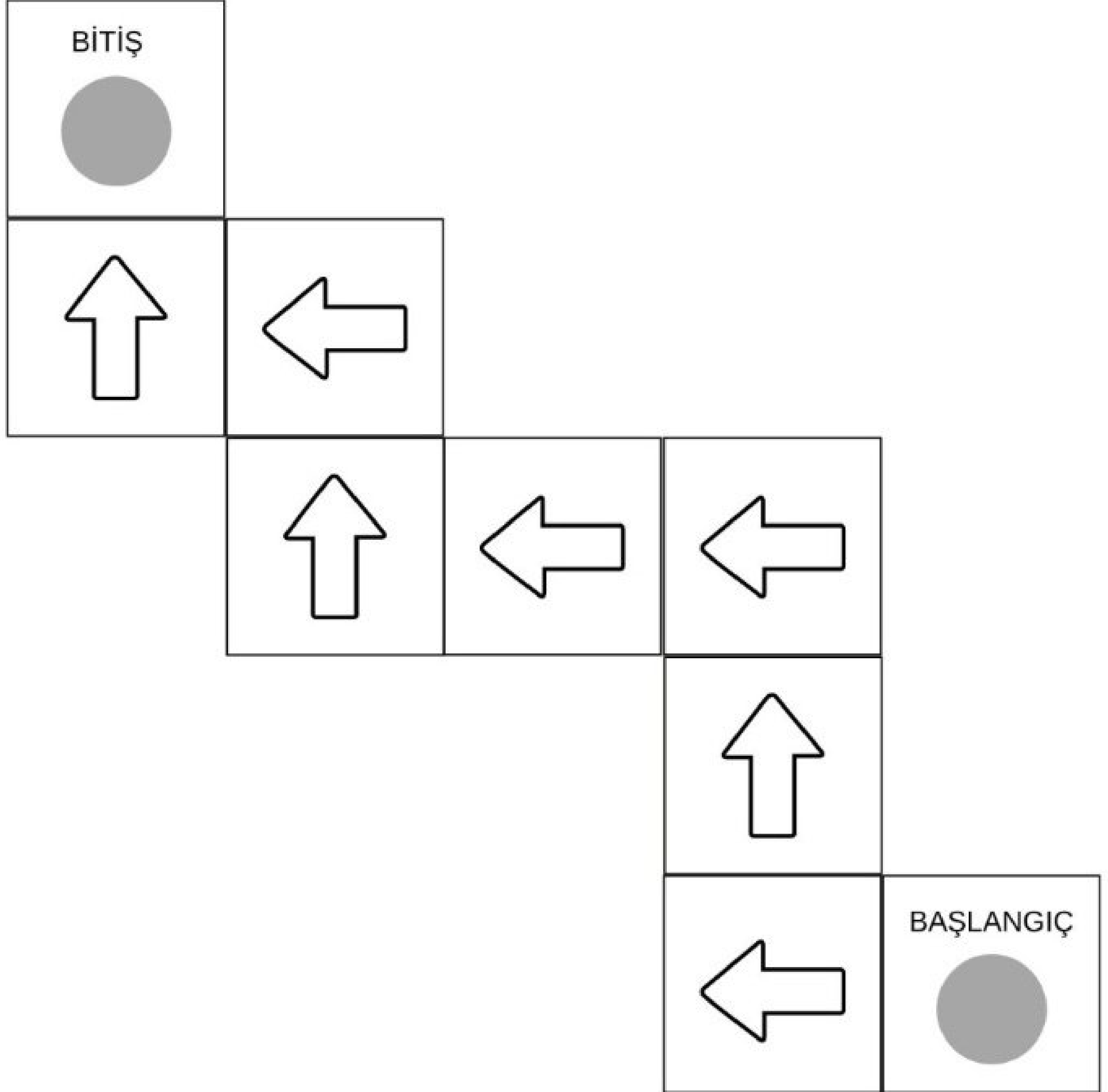


Bakışların yanına yönüne göre uygun oku çizer misin?




İsim:

Başlangıç noktasından bitiş noktasına giden okları okları boyayarak yolu ortaya çıkar.







Adım Adım Kodluyorum



Kardan adamı verilen kodu kullanarak 1 numaralı kartanesinden 2 numaralı kartanesine ulaştır.

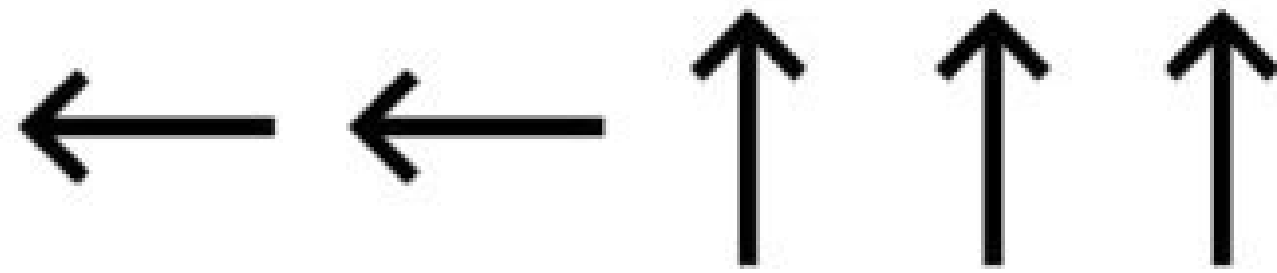





Hazırlayan : Cansu DENİZ EKMEKÇİ - GÖNEN Şehit Cengiz Topel Anaokulu

Rasim Bekki/ İbrahim Ethem Akıncı Ortaokulu


Efe sokak hayvanlarını beslemek için kediye ulaşmaya çalışıyor. Aşağıdaki kodu kullanarak onu kediye ulaştırır mısın?

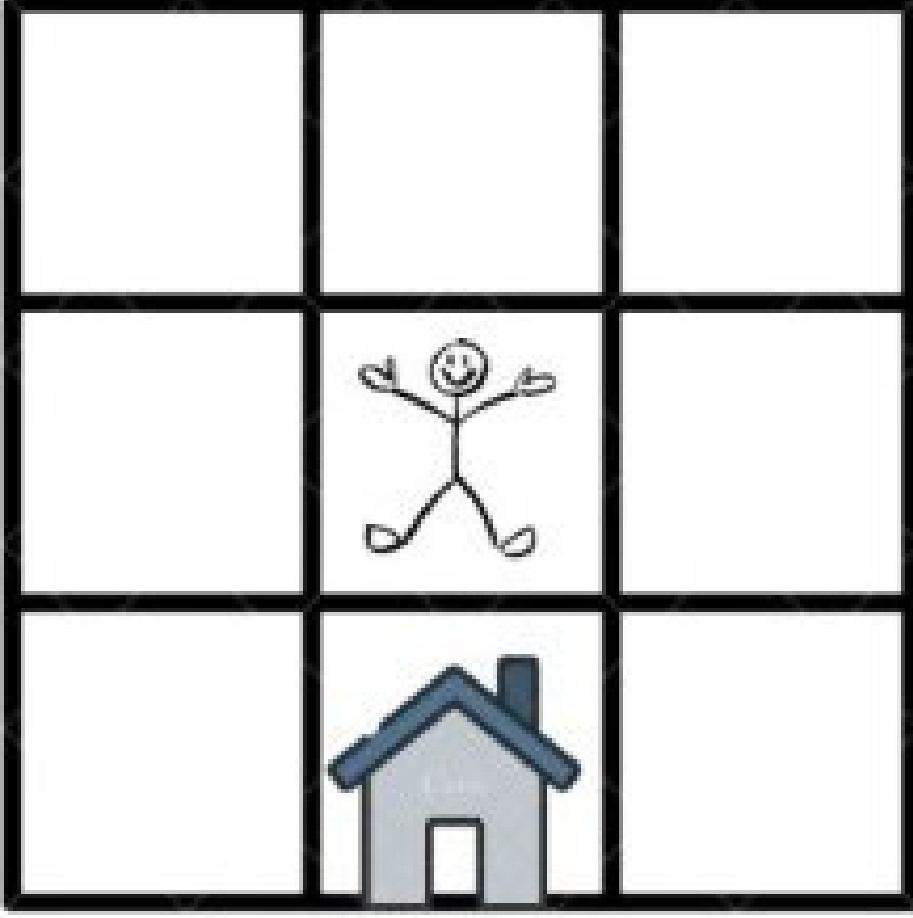


Hatice etin / Beşeylül İlkokulu



Mustafa Öğrenim görmek için okula gitmek istiyor.

Mustafa'yı okullarla okula götürelim

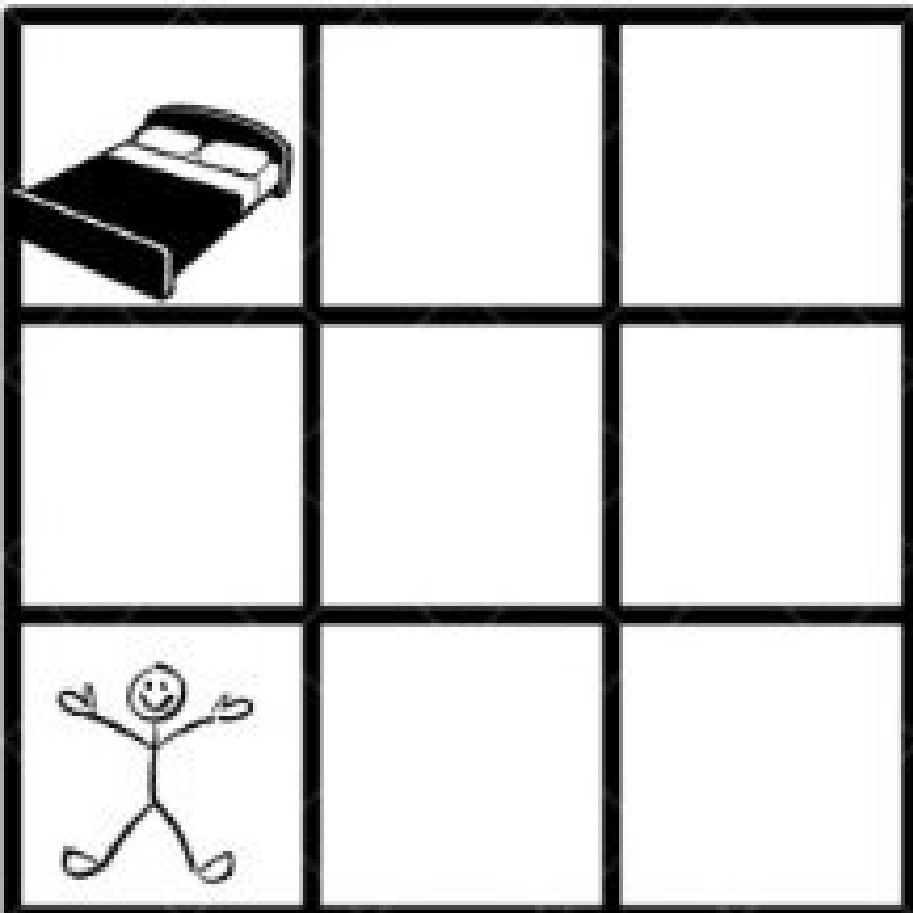





Çöp adam evine ulaşmak için hangi yöne gitmeli? Aşağıdaki kutucuğa çizelim.



Çöp adam parka ulaşmak için hangi yöne gitmeli? Aşağıdaki kutucuklara çizelim.



Çöp adam yatağa ulaşmak için hangi yöne gitmeli? Aşağıdaki kutucuklara çizelim.

